Name _____

Dr. Seuss Subtraction

Directions: Put an X on the ones you're taking away, and then count how many are left over. Write your answer on the line.

5 - 3 = ___	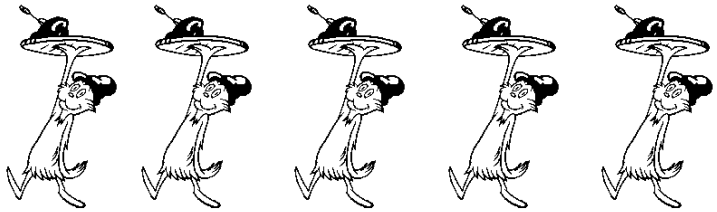
6 - 1 = ___	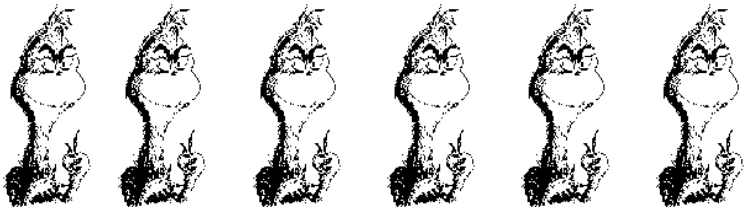
7 - 6 = ___	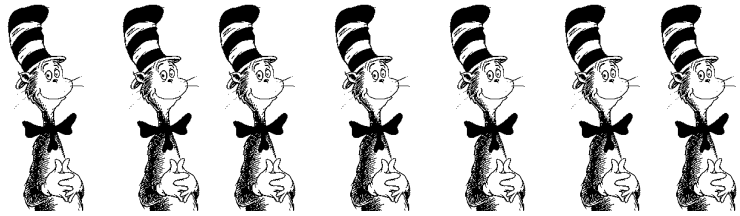
9 - 3 = ___	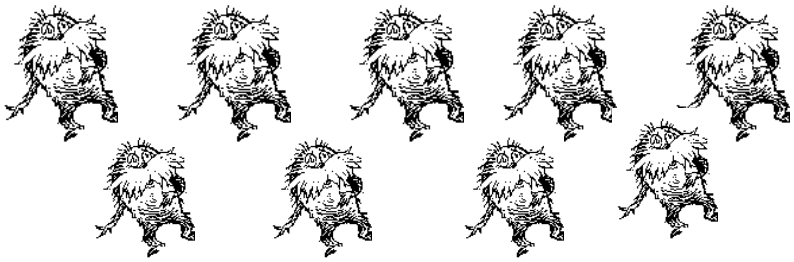
10 - 6 = ___	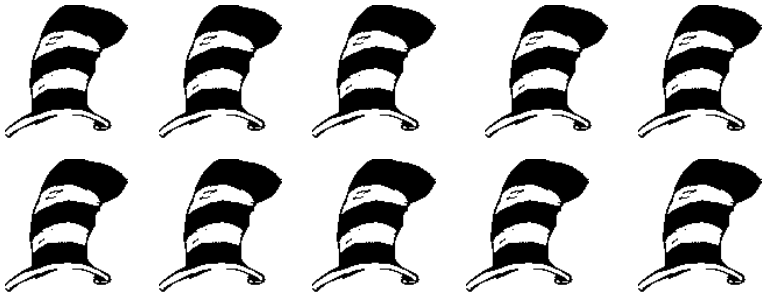

1 2 3 4 5 6 7 8 9 10

Name _____

Dr. Seuss Subtraction

Directions: Put an X on the ones you're taking away, and then count how many are left over. Write your answer on the line.

5 - 1 = ____	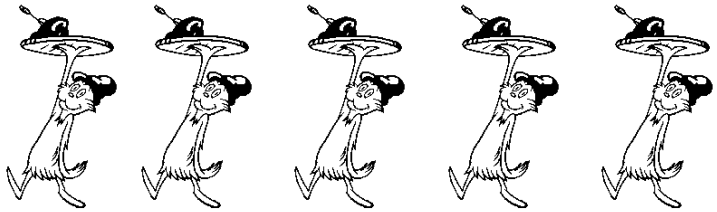
6 - 3 = ____	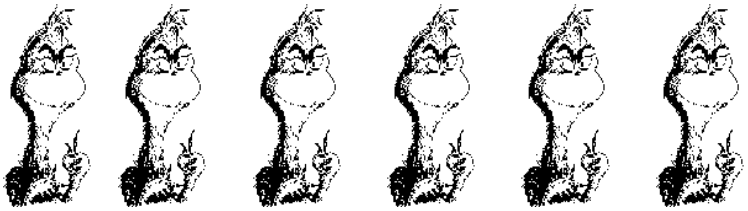
7 - 2 = ____	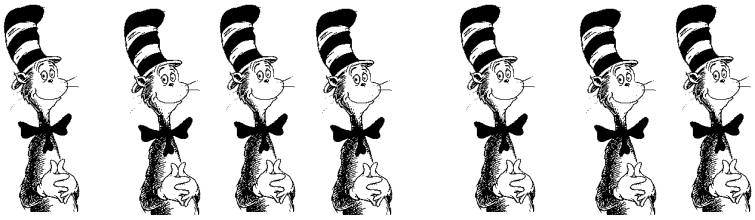
5 - 4 = ____	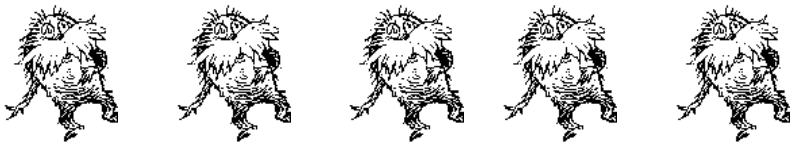
4 - 2 = ____	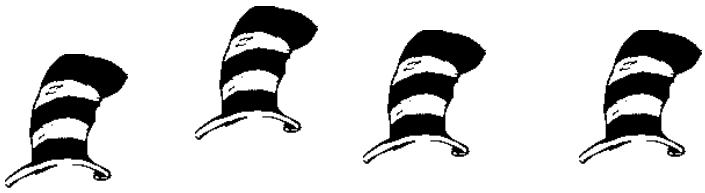

1 2 3 4 5 6 7